Lesson 2.1 - What Power Does It Need?

NAME _____

Tally the number of things that use battery power, mains electricity power & the power of your imagination!

You can cut out the pictures to help you.

- BATTERY POWER
- MAINS ELECTRICITY POWER
- IMAGINATION POWER!

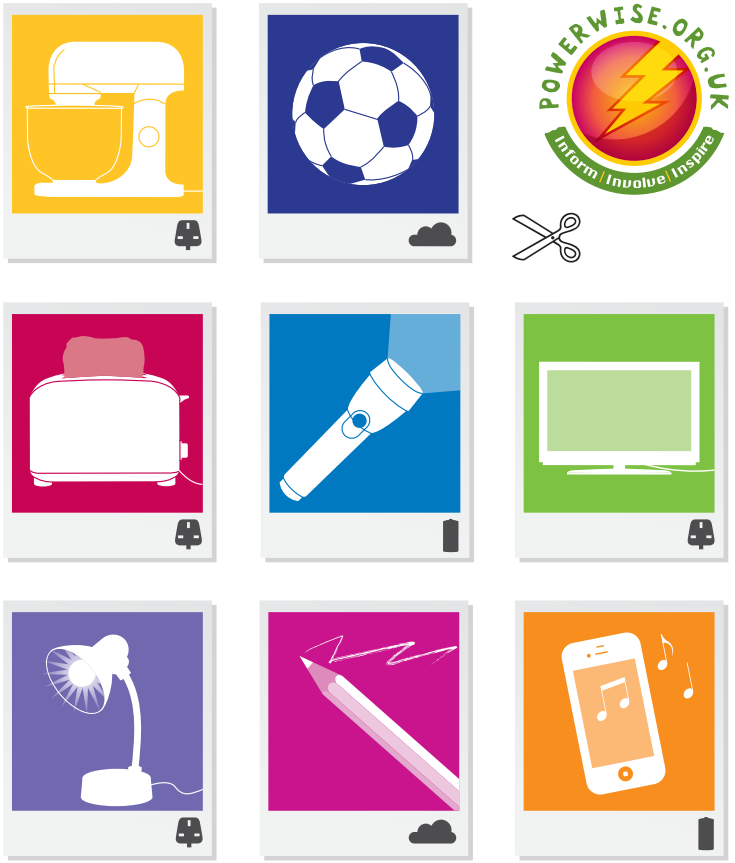

Colour in the bar chart to show how many items are powered in each way.

BATTERY POWER	MAINS ELECTRICITY POWER	IMAGINATION POWER
1	1	1
2	2	2
3	3	3
4	4	4
5	5	5

Q Which powers the most items?

A _____

Q Which powers the least items?

A _____

Q How many more things are powered by mains electricity than battery?

A _____

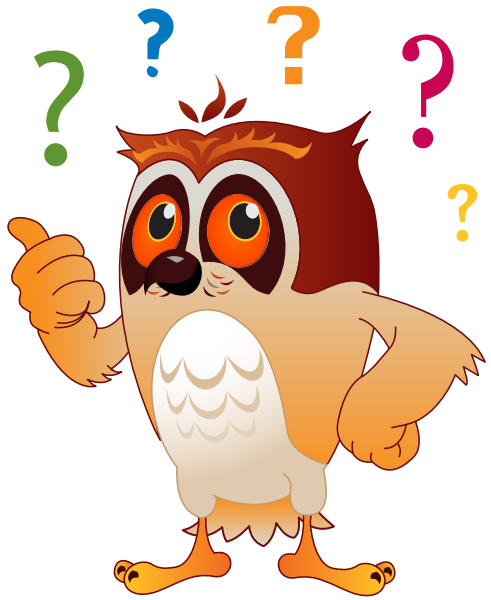

SCOTTISHPOWER